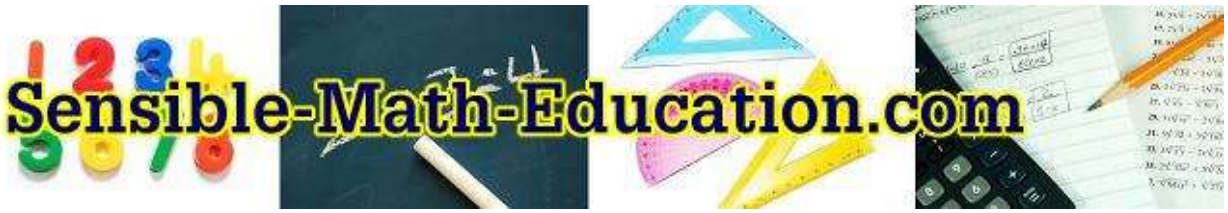

Learning Thirds

What fraction of each set is red? Answer in fraction form.

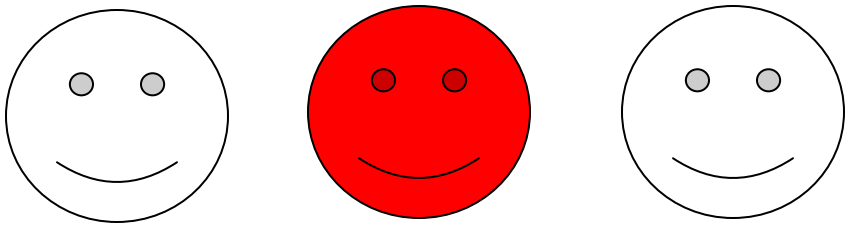

_____

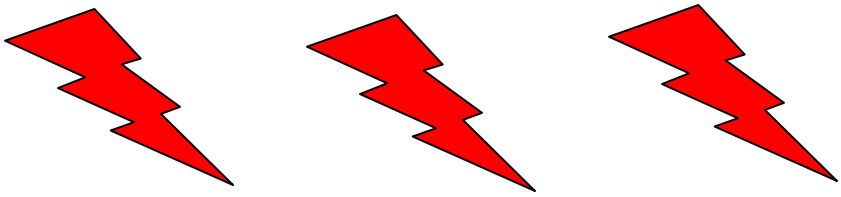

_____

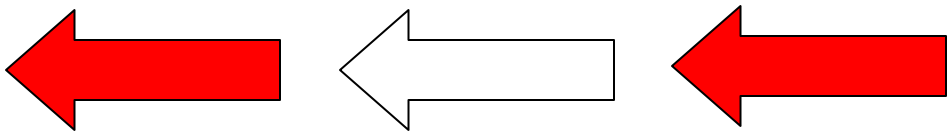

_____

www.Sensible-Math-Education.com **2nd grade math practice ©**